Matching fractions to a picture

Grade 1 Fractions Worksheet

What fraction of each shape is colored? Circle the correct answer.

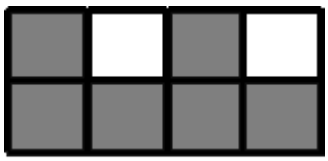

$\frac{3}{8}$ $\frac{4}{8}$ $\frac{6}{8}$ $\frac{7}{8}$

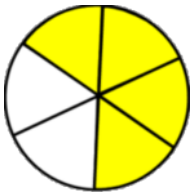

$\frac{4}{5}$ $\frac{4}{6}$ $\frac{4}{7}$ $\frac{4}{8}$

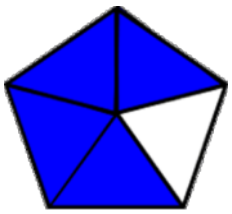

$\frac{2}{3}$ $\frac{3}{4}$ $\frac{4}{5}$ $\frac{5}{6}$

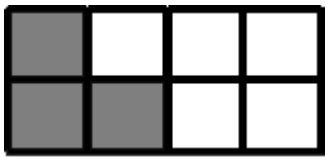

$\frac{3}{4}$ $\frac{3}{8}$ $\frac{5}{8}$ $\frac{3}{6}$

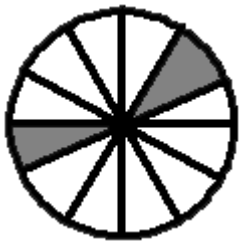

$\frac{2}{10}$ $\frac{3}{10}$ $\frac{4}{12}$ $\frac{2}{12}$

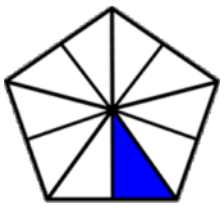

$\frac{3}{5}$ $\frac{1}{5}$ $\frac{1}{8}$ $\frac{1}{10}$

© www.k5learning.com

Matching fractions to a picture

Grade 1 Fractions Worksheet

What fraction of each shape is colored? Circle the correct answer.

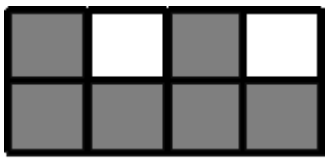

$\frac{3}{8}$ $\frac{4}{8}$ $\frac{6}{8}$ $\frac{7}{8}$

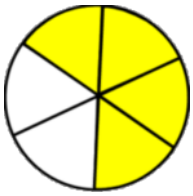

$\frac{4}{5}$ $\frac{4}{6}$ $\frac{4}{7}$ $\frac{4}{8}$

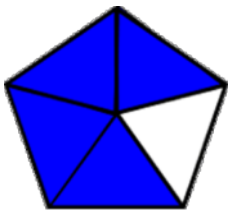

$\frac{2}{3}$ $\frac{3}{4}$ $\frac{4}{5}$ $\frac{5}{6}$

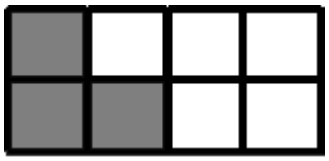

$\frac{3}{4}$ $\frac{3}{8}$ $\frac{5}{8}$ $\frac{3}{6}$

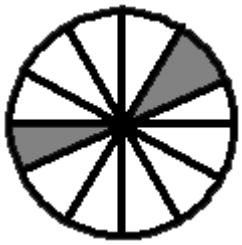

$\frac{2}{10}$ $\frac{3}{10}$ $\frac{4}{12}$ $\frac{2}{12}$

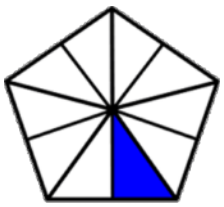

$\frac{3}{5}$ $\frac{1}{5}$ $\frac{1}{8}$ $\frac{1}{10}$

© www.k5learning.com