Fractions

What fraction does the colored area show?
Color in the bubble next to the correct answer.

1. 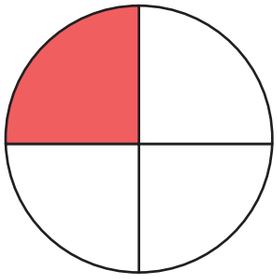

○ $\frac{1}{2}$ ○ $\frac{3}{4}$ ○ $\frac{1}{4}$ ○ $\frac{1}{3}$

2. 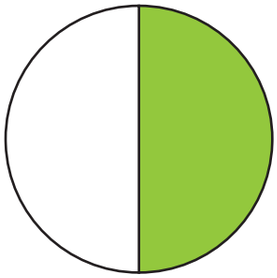

○ $\frac{2}{3}$ ○ $\frac{2}{4}$ ○ $\frac{1}{4}$ ○ $\frac{1}{2}$

3. 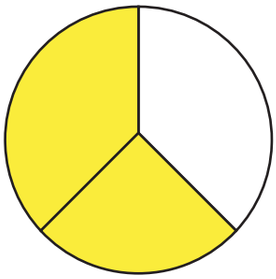

○ $\frac{3}{4}$ ○ $\frac{1}{2}$ ○ $\frac{2}{3}$ ○ $\frac{1}{3}$

4. 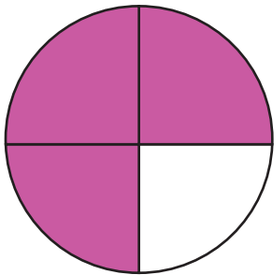

○ $\frac{2}{4}$ ○ $\frac{3}{4}$ ○ $\frac{1}{3}$ ○ $\frac{1}{4}$

5. 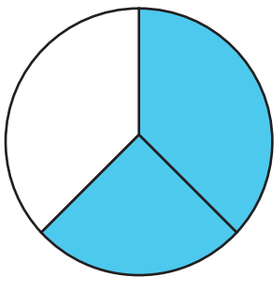

○ $\frac{3}{4}$ ○ $\frac{1}{3}$ ○ $\frac{2}{4}$ ○ $\frac{2}{3}$

© 2007 - 2020 Education.com