Наставен лист по Математика за I одделение
Тема: Геометрија
Симетрија, има или нема?

1

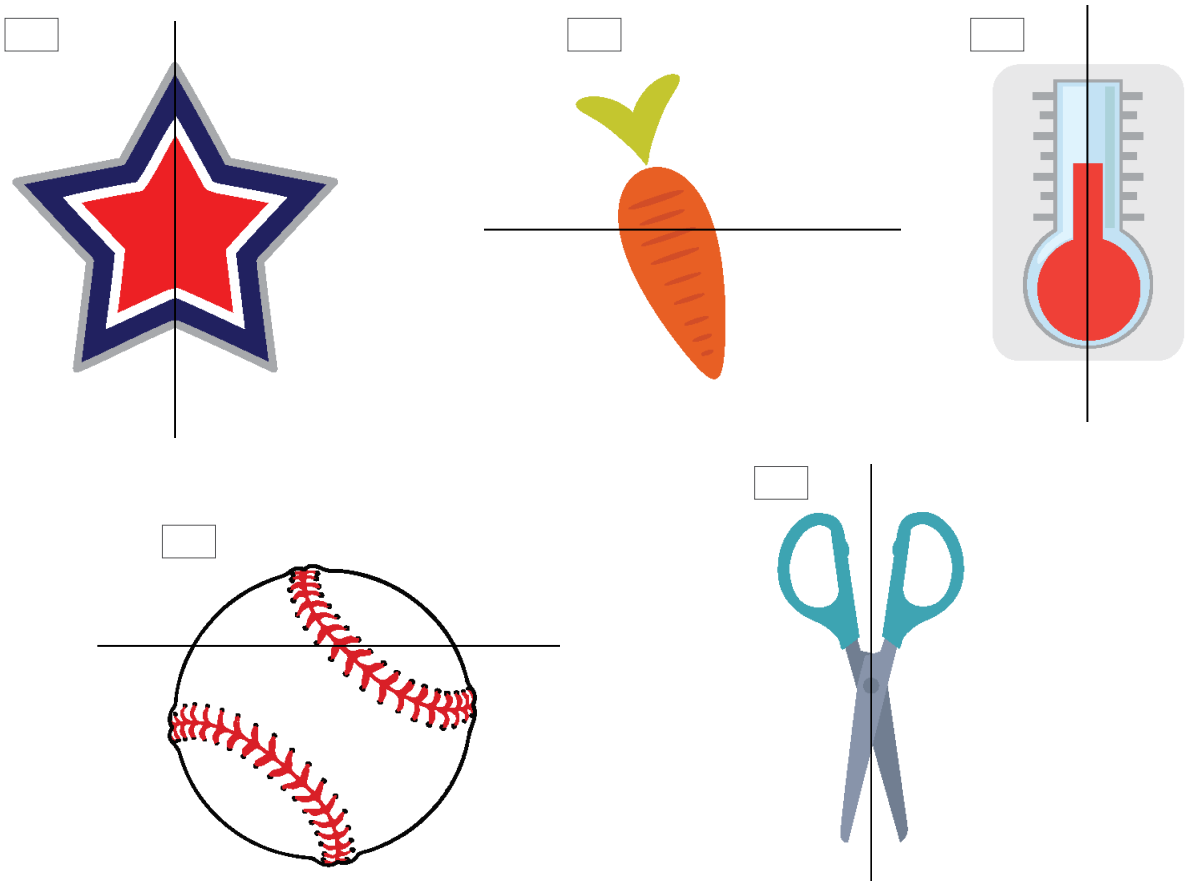

Обој го квадратчето до сликата каде што има оска на симетрија?

2

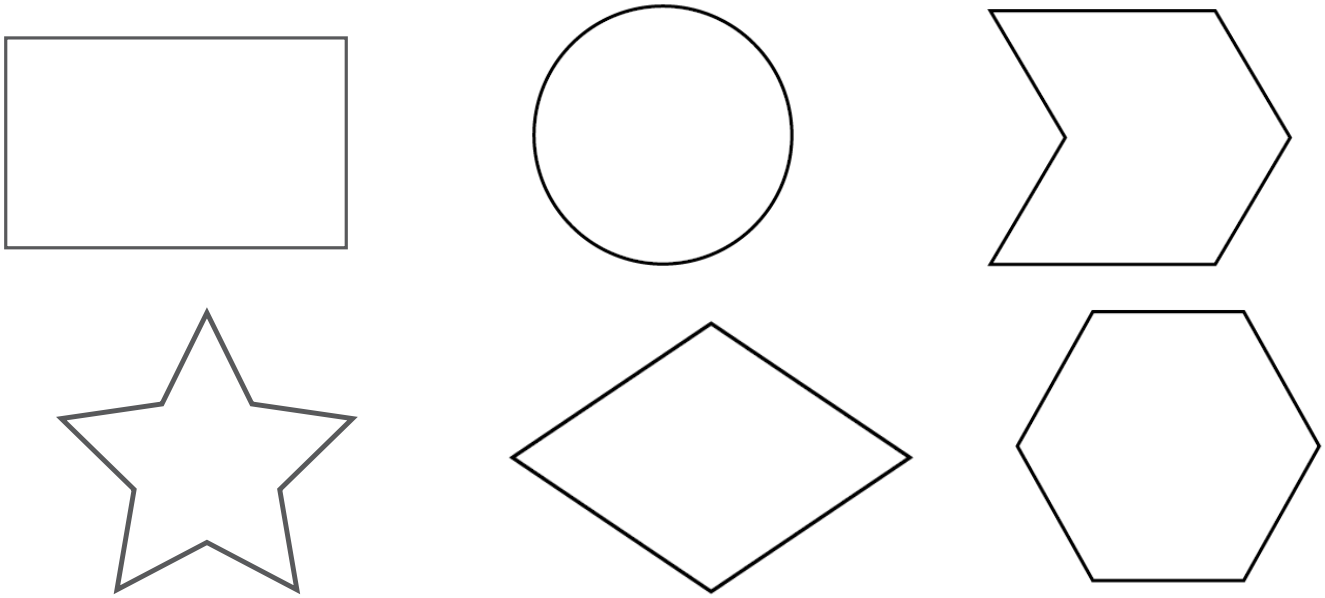

Повлечи оска на симетрија кај 2Д формите?

Презиме и име: